Add to 10 Worksheet

Color the empty circles and write the numbers that make up 10 in each box.

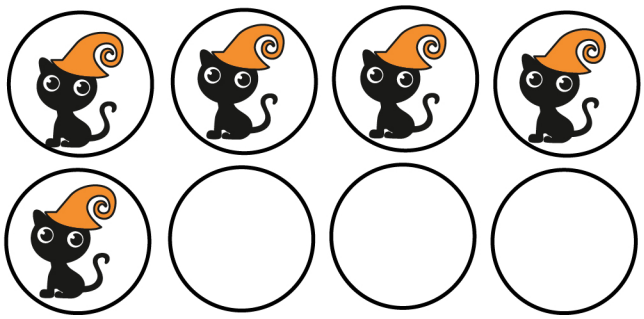

5 + _____ = 10

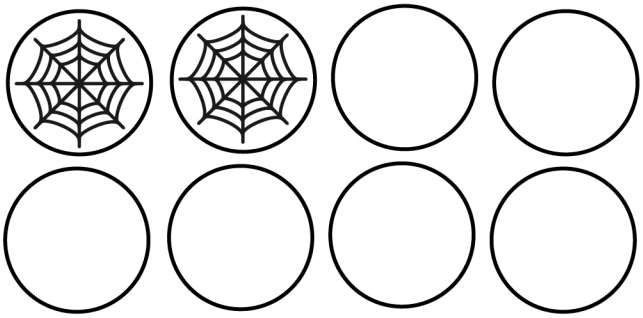

2 + _____ = 10

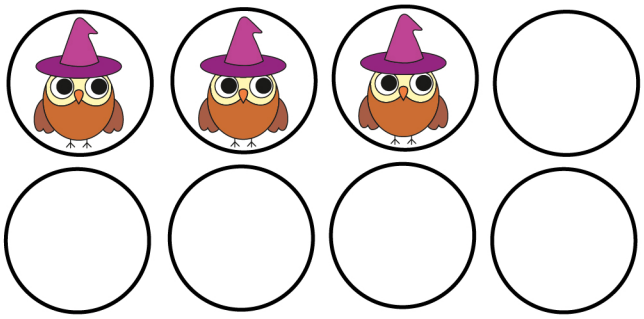

3 + _____ = 10

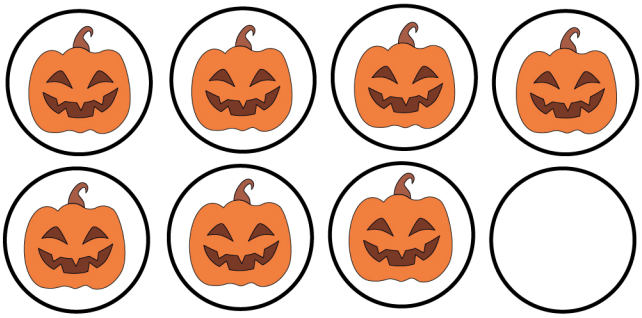

7 + _____ = 10

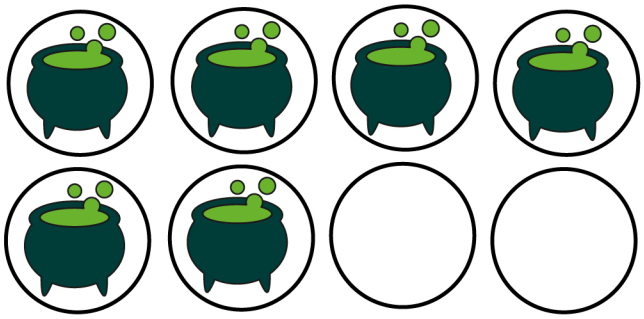

6 + _____ = 10

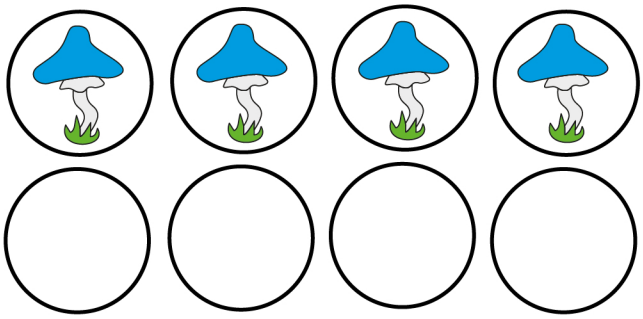

4 + _____ = 10