Counting Numbers 1-10

Count the number of objects:

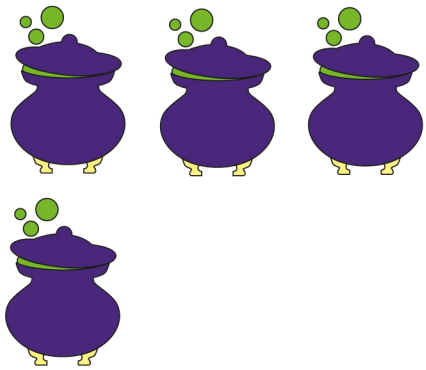

How many ____?

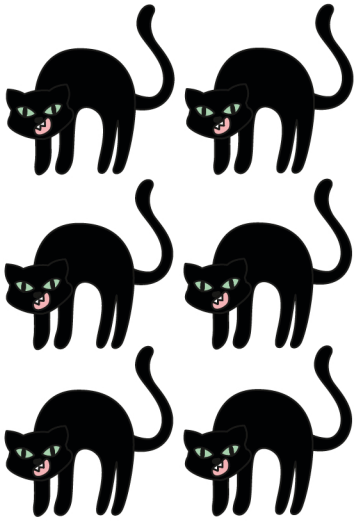

How many ____?

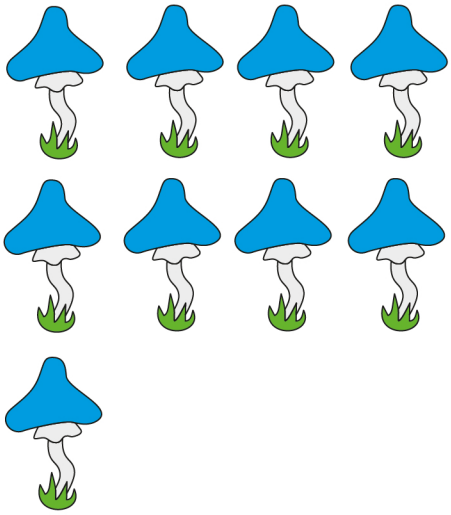

How many ____?

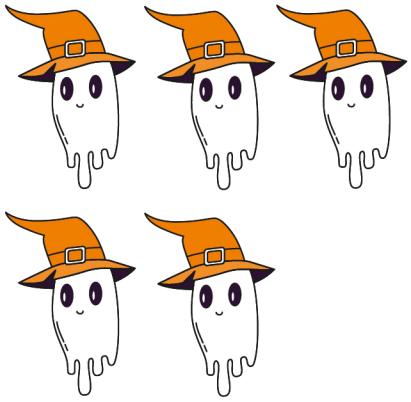

How many ____?